Mapping

Name: Mr. C.

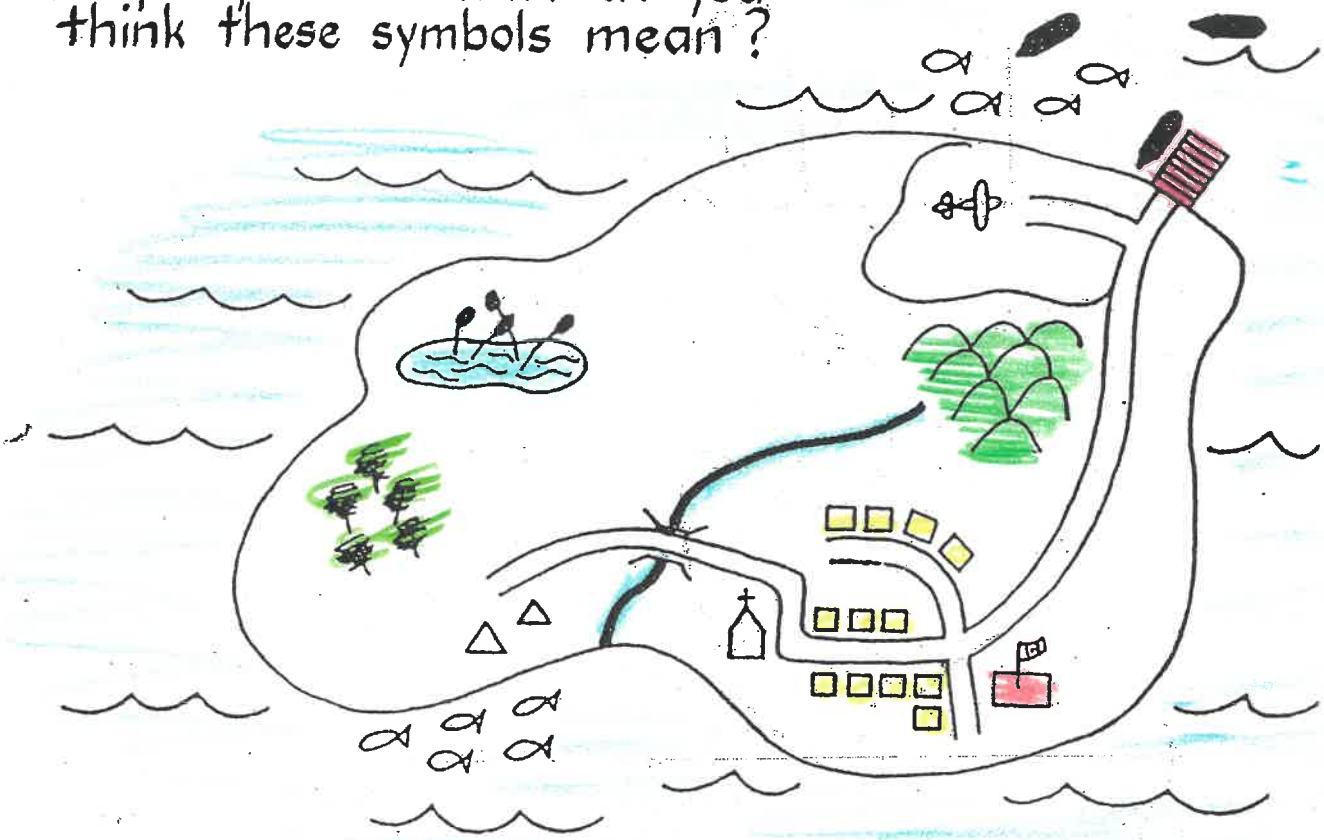

Map Symbols - what do you think these symbols mean?

	pond		church		dock
	trees		houses		boats
△	camp		school		river
)(	bridge	=	road		airport
	fish		hills		sea

You have just made a key or legend.
In order for readers to understand a map, the map maker (or cartographer) must make a legend.